math Antics Exercises

Name:

Date:

Points, Lines and Planes

1

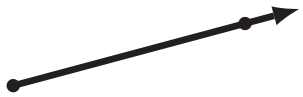

Fill in the blank.

This is a ray

2

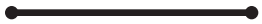

Fill in the blank.

This is a line segment

3

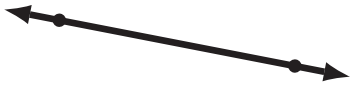

Fill in the blank.

This is a line

4

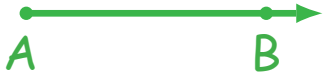

Draw a ray and label it AB.

drawing will vary

5

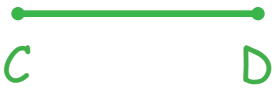

Draw a line segment and label it CD.

drawing will vary

6

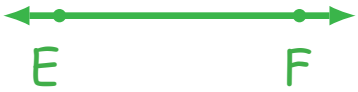

Draw a line and label it EF.

drawing will vary

7

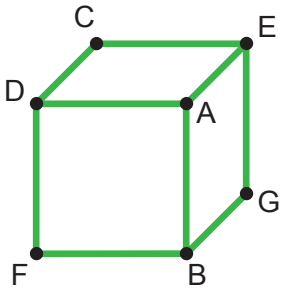

Draw line segments from:

Point A to Point B
Point E to Point C
Point G to Point B
Point F to Point B
Point A to Point E
Point D to Point F
Point C to Point D
Point D to Point A
Point E to Point G

How many dimensions does this object have? 3

8

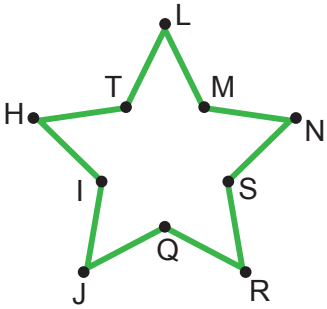

Draw line segments from:

Point H to Point I
Point I to Point J
Point L to Point M
Point M to Point N
Point Q to Point R
Point R to Point S
Point H to Point T
Point T to Point L
Point J to Point Q
Point S to Point N

How many dimensions does this object have? 2

See Video for step-by-step solutions to each problem.

© 2013 Math Plus Motion, LLC